Electrical Circuits Symbols

Draw a line to match the component to its symbol.

cell	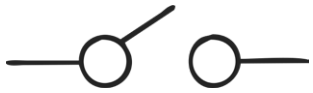
battery	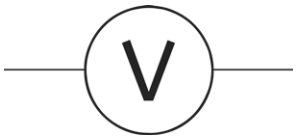
lamp	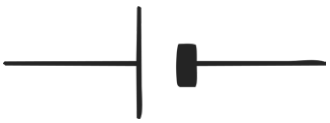
switch	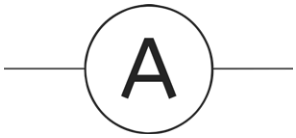
voltmeter	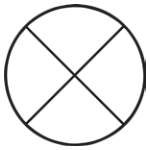
ammeter	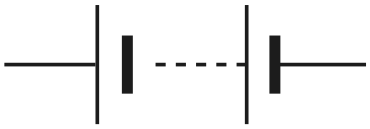

Electrical Circuits Symbols **Answers**

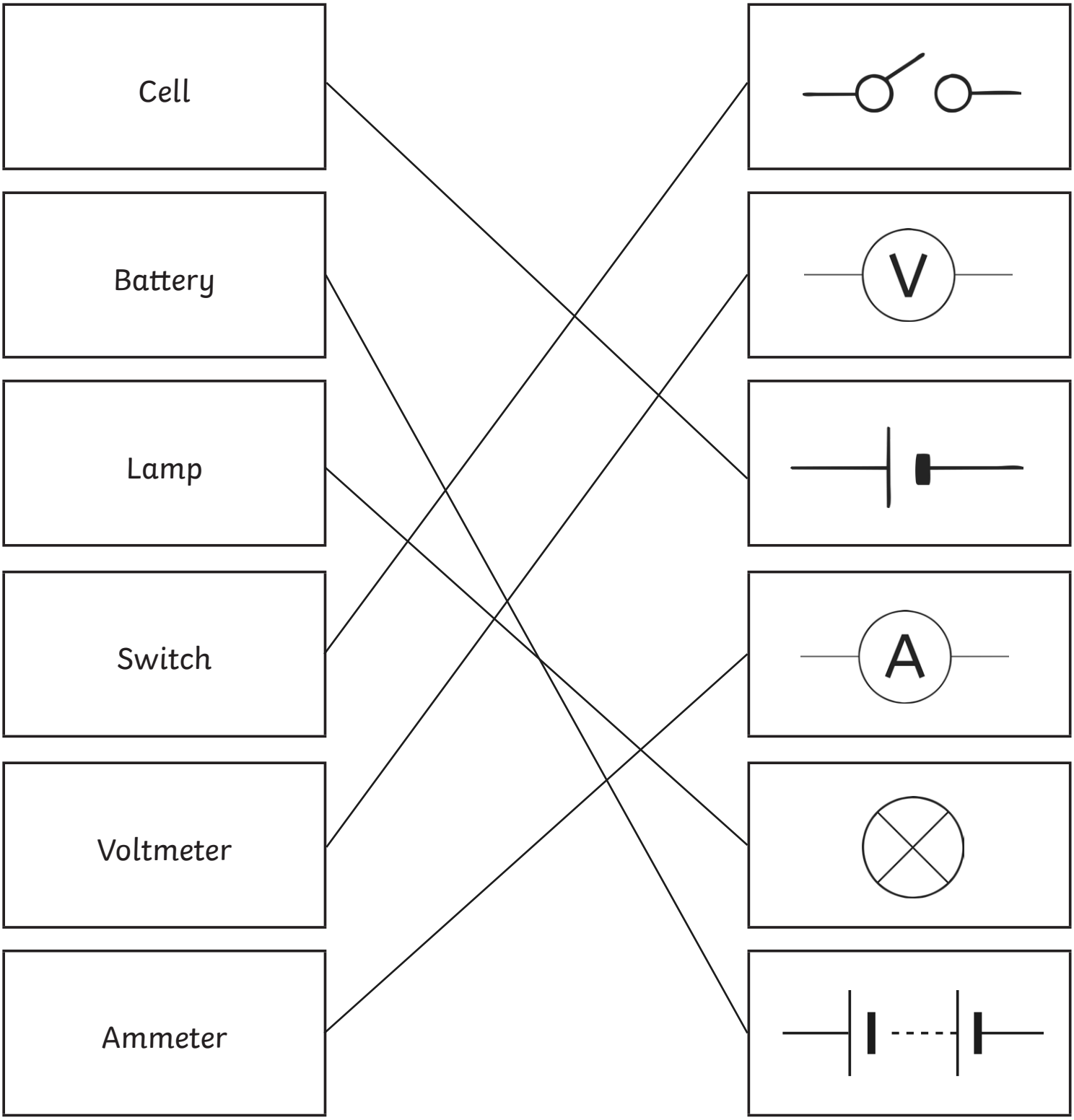

Draw a line to match the component to its symbol.